Name: _____ Date: _____

Telling time Worksheet

Draw the hands on the clock.

1 a. 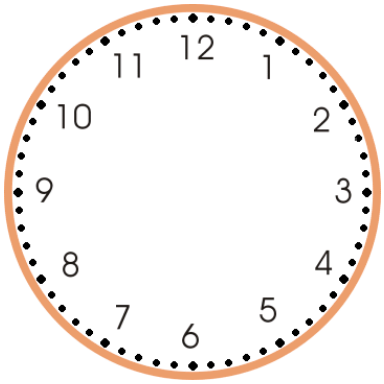 11:15	**1 b.** 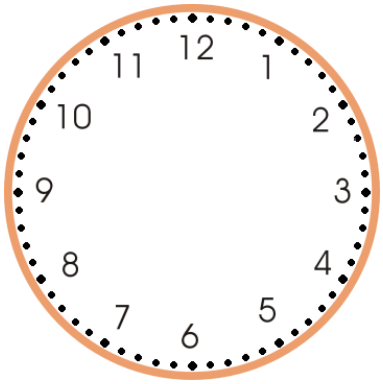 2:40
2 a. 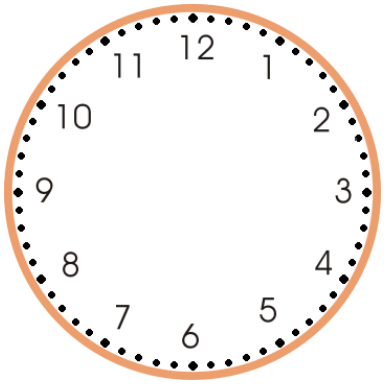 9:40	**2 b.** 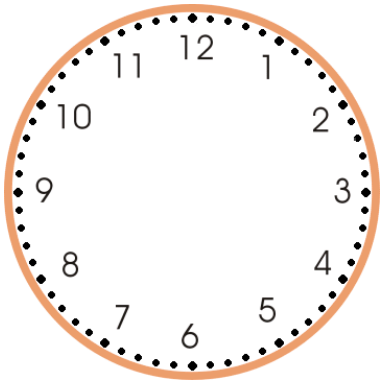 12:50
3 a. 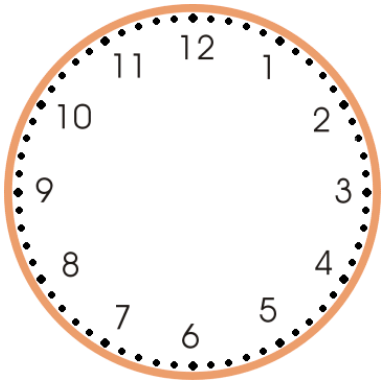 12:25	**3 b.** 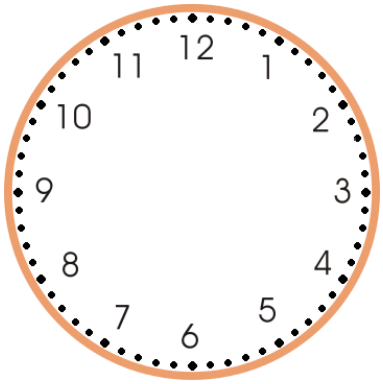 5:10

Copyright Homeschoolmath.net - **www.HomeschoolMath.net/worksheets**. *Permission to copy:* You are free to copy this worksheet to any number of students for their mathematics work. Do not distribute on websites, books, or any such material without permission.

Name: _____ Date: _____

Answer Key

1 a. 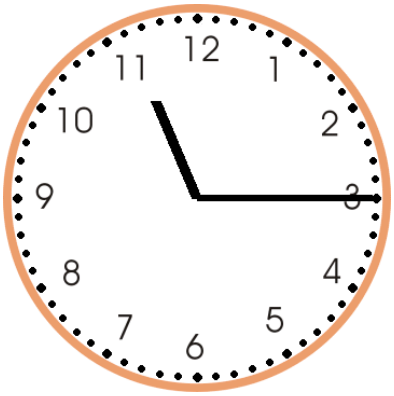 11:15	**1 b.** 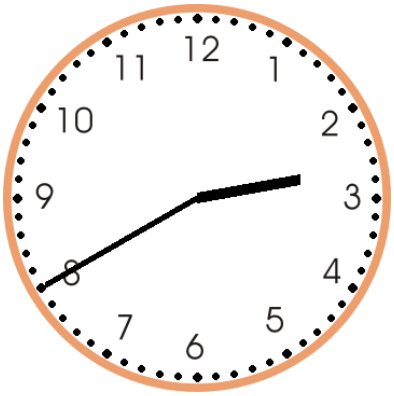 2:40
2 a. 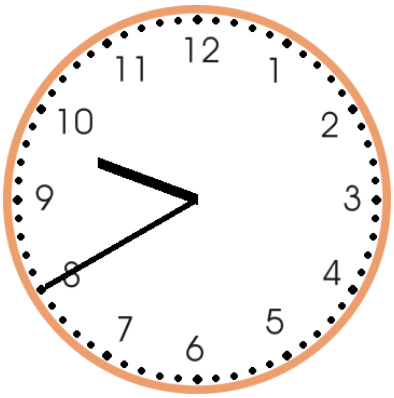 9:40	**2 b.** 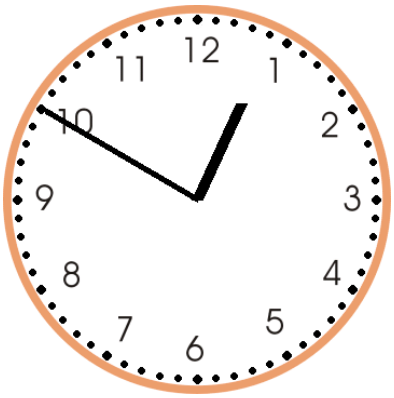 0:50
3 a. 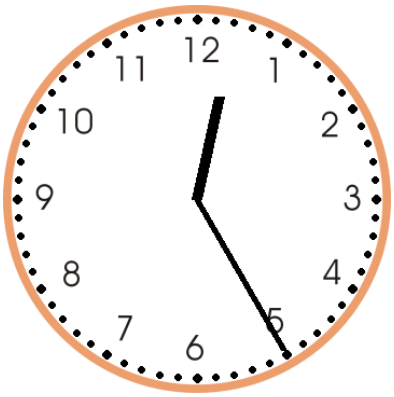 0:25	**3 b.** 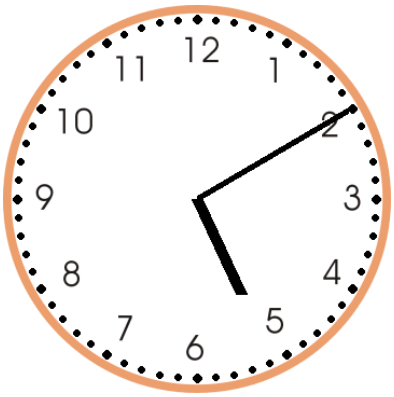 5:10

Copyright Homeschoolmath.net - **www.HomeschoolMath.net/worksheets**. *Permission to copy:* You are free to copy this worksheet to any number of students for their mathematics work. Do not distribute on websites, books, or any such material without permission.