Name: _____ Date: _____

Telling time Worksheet

Draw the hands on the clock.

1 a. 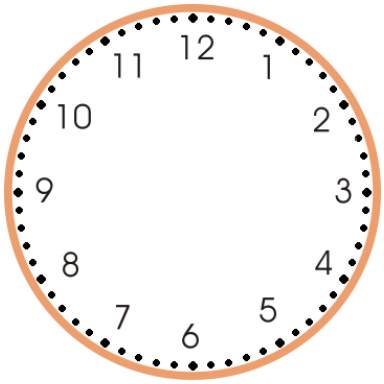 6:00	**1 b.** 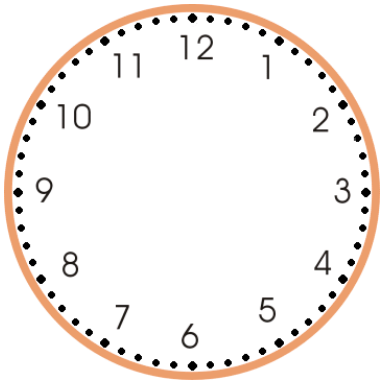 8:00
2 a. 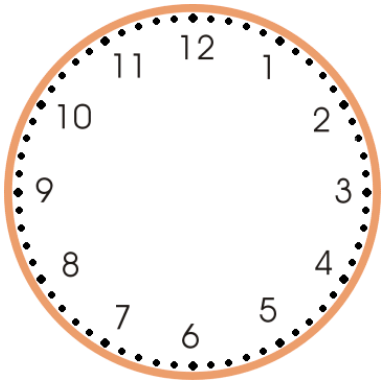 2:00	**2 b.** 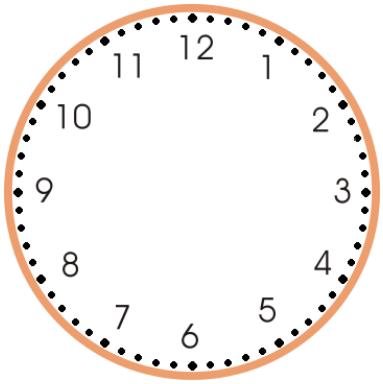 9:00
3 a. 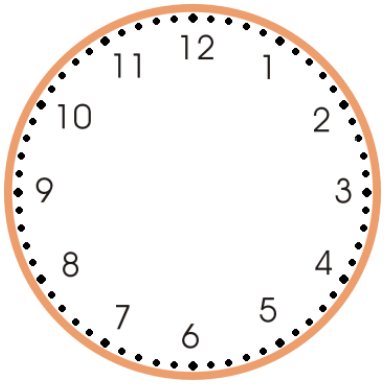 4:00	**3 b.** 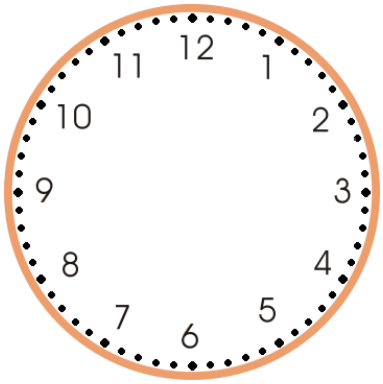 10:00

Copyright Homeschoolmath.net - **www.HomeschoolMath.net/worksheets**. *Permission to copy:* You are free to copy this worksheet to any number of students for their mathematics work. Do not distribute on websites, books, or any such material without permission.

Name: _____ Date: _____

Answer Key

1 a. 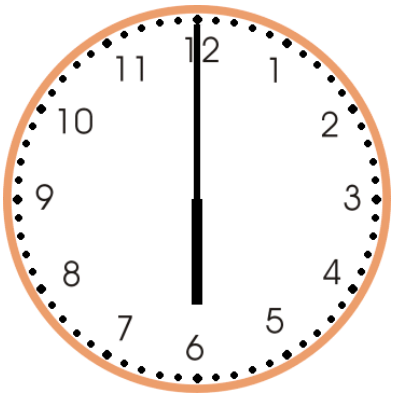 6:00	**1 b.** 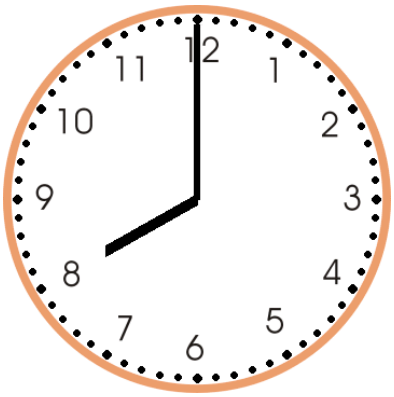 8:00
2 a. 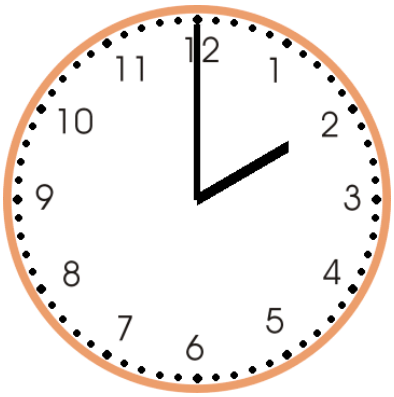 2:00	**2 b.** 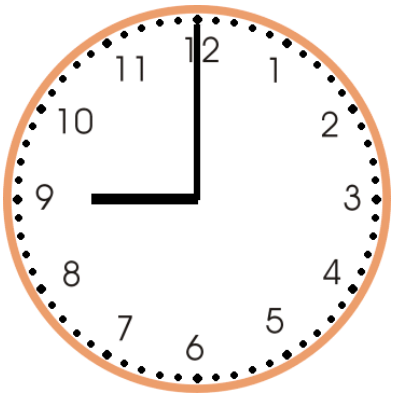 9:00
3 a. 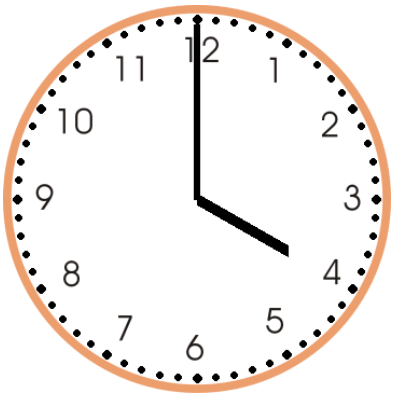 4:00	**3 b.** 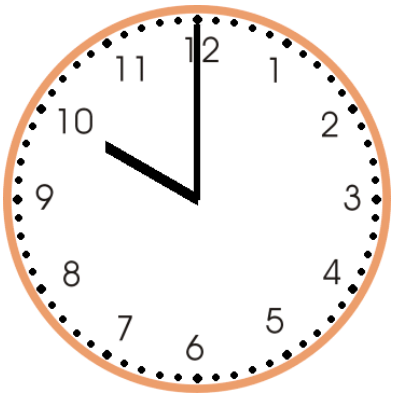 10:00

Copyright Homeschoolmath.net - **www.HomeschoolMath.net/worksheets**. *Permission to copy:* You are free to copy this worksheet to any number of students for their mathematics work. Do not distribute on websites, books, or any such material without permission.